THIRD SPACE LEARNING

5th Grade New Jersey State Practice Math Test

New Jersey Practice Test Grade 5

Grade 5

Questions

Name: ..... Class: .....

Date: ..... Score: .....

Unit 1
12 questions

You are NOT permitted to use calculators.

1 Emma wrote down two patterns.

Pattern A: 0, 12, 24, 36, 48, 60...
Pattern B: 0, 4, 8, 12, 16, 20...

Which statement correctly compares Emma's patterns?

A. The numbers in both patterns start odd, then become even.
B. The numbers in both patterns alternate between odd and even.
C. The numbers in Pattern B are 8 more than the numbers in Pattern A.
D. The numbers in Pattern A are 3 times the numbers in Pattern B.

© **Third Space Learning 2024.** You may photocopy this page.

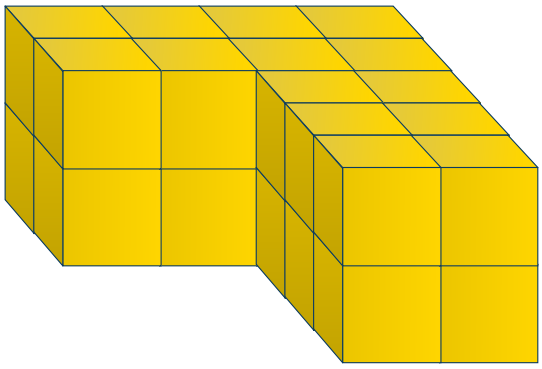

2 The composite shape below is made up of unit cubes. What is the volume, in cubic units, of the composite shape?

Enter your answer in the space provided.
Volume: _____ cubic units

3 Nikki is building a rectangular billboard for her senior project. The billboard is 15 feet wide and 9 feet long.

Part A:
Write an equation that represents the area of Nikki's billboard. In your equation, let b represent the area of Nikki's billboard. Then solve your equation. Use the space below to enter your answer.

Answer

© **Third Space Learning 2024.** You may photocopy this page.

Part B:

Nikki is making a border to go around the billboard. This border will be placed along the edge, except where there is a 3 ft figure in one of the corners. The material she is using to make the border costs $2 for one foot.

Write an expression that represents the total cost of the border.

Explain how you found your expression. Use the space below to write your expression and your explanation.

Answer

Part C:

Use your expression from Part B to find the total cost, in dollars, of the border.

Answer

4 Select the option that makes this true.

The value of the 7 in 57.854 is _____the value of the 7 in 54.078

A. 10 times
B. $\frac{1}{10}$
C. 100 times
D. $\frac{1}{100}$

© Third Space Learning 2024. You may photocopy this page.

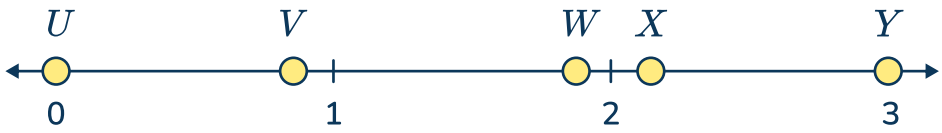

5 A certain fraction is greater than 0 and less than 1. When that fraction is multiplied by 3, which point(s) on the number line could be the answer? Select all the correct answers.

A. Point U
B. Point V
C. Point W
D. Point X
E. Point Y

6 Find the solution:

3(12 x 6 + 8) - 4 ÷ 2 + 2

Answer:_____

© Third Space Learning 2024. You may photocopy this page.

7 Camilla found the product of 327 and 43. Her work is shown below. Her teacher was unable to read one of the numbers in her work. What number belongs in the box where the number the teacher can't read is?

			1	2 2	
			3	2	7
		×		4	3
			1 9	8	1
+	1	1 3,		8	0
	1	4,	0	6	1

Place your answer in the space:_____

8 Michelle makes the statement "Rectangles are sometimes parallelograms." In the space below, explain if Michelle's space is correct or not.

Answer

© Third Space Learning 2024. You may photocopy this page.

9 The table below lists the prices of some of the top selling fruits at the grocery store.

Item	Size	Price
Bananas	1 bunch	$0.72
Blueberries	10 oz container	$3.99
Strawberries	16 oz container	$4.89
Avocado	1 avocado	$1.29
Watermelon	1 watermelon	$9.87
Oranges	4 lb bag	$5.75

Part A:

How much would it cost to buy 2 watermelons and 3 bunches of bananas?
Use the space to write your answer and show your work.

Answer

Part B:

If you have $11, will you have enough money to buy 1 watermelon and 1 avocado?
Provide an explanation in the box below.

Answer

© **Third Space Learning 2024.** You may photocopy this page.

10 Noah built a new garden bed in his backyard. He needs to fill it with $10\frac{1}{4}$ cubic yards of soil. He has already poured in $7\frac{5}{12}$ cubic yards of soil. How much more soil does he need to pour in to fill the garden bed? Answer in lowest terms. Place the answer in the space below.

Answer:_____

---

11 Which expression represents the statement, "The sum of 6 and 7 subtracted from 20"

A. 20 - 6 + 7
B. 20 + 6 + 7
C. (20 - 6) + 7
D. 20 - (6 + 7)

---

12 Select the number that is represented by,
$8 \times 100 + 6 \times 10 + 3 \times 1 + 9 \times \frac{1}{100}$

A. 863.9
B. 86.39
C. 863.09
D. 863.009

© **Third Space Learning 2024.** You may photocopy this page.

Unit 2
8 questions

You are NOT allowed to use a calculator.

1 Yeva and her 3 friends go out to eat at a restaurant. At the end of the meal, the total bill is $72.36. They decide to split the bill equally. How much will each friend pay?

A. $289.44
B. $24.12
C. $18.09
D. $217.08

---

2 The temperature of a lake is about 86.3°. If the temperature was rounded to the nearest tenth, what are three possible actual temperatures of the lake?

Place your answers in the box below:

Answer

© **Third Space Learning 2024.** You may photocopy this page.

3 There are two lizard tanks in Mr. Teasley's science classroom, Tank A and Tank B. Each tank has two sections.

Part A:
One section of Tank A has a volume of 28 cubic feet. The volume of the other section of Tank A has a volume of 102 cubic feet. What is the total volume, in cubic feet, of Tank A?

Answer

Part B:
Tank B has the same volume as Tank A. The volume of one section of Tank B is 68 cubic feet. What is the volume in cubic feet of the other section of Tank B?

Answer

© **Third Space Learning 2024.** You may photocopy this page.

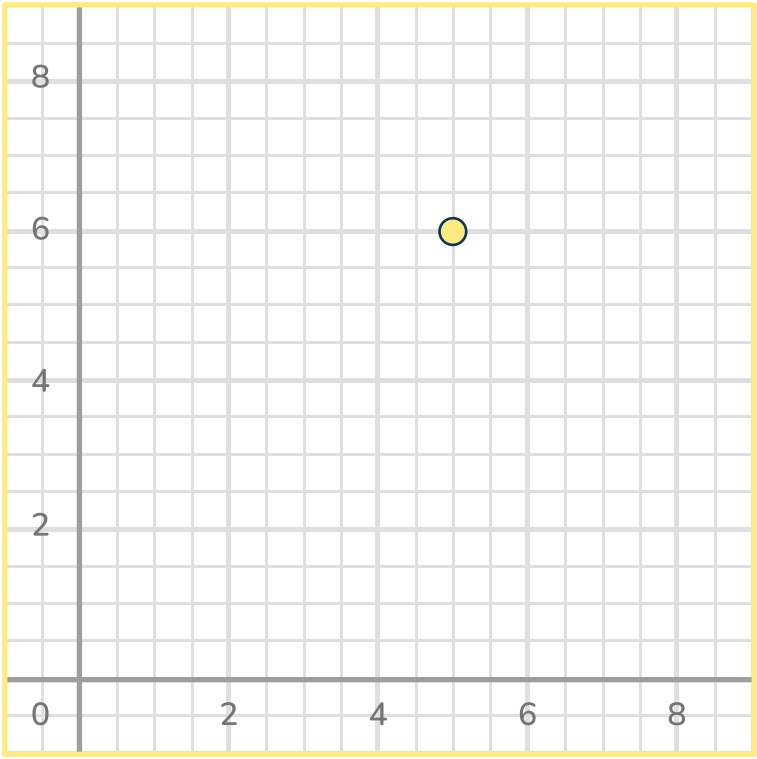

4 Identify the ordered pair on the graph below. Use the space to write your answer.

Ordered pair:_____

5 Round 12,380.806 to the nearest hundredth. Use the space to write your answer.

Answer: _____

© Third Space Learning 2024. You may photocopy this page.

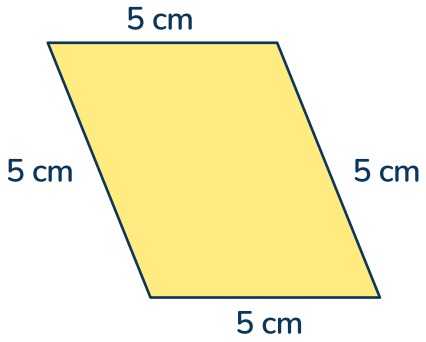

6 Select all the names that the shape can be classified as:

A. Rhombus
B. Rectangle
C. Square
D. Parallelogram
E. Quadrilateral

7 Four chocolate bars are shared equally between 5 people. Write a fraction representing the amount of each chocolate bar each person will get. Place your answer in the box below.

Answer

© Third Space Learning 2024. You may photocopy this page.

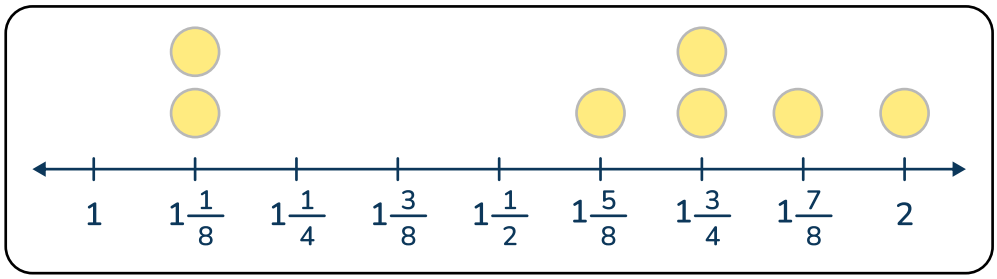

8 The line plot below shows the heights of Jamal's plants in inches.

Part A:

What is the total height, in inches, of the 3 shortest plants? Use the space below to show your work.

Answer

Part B:

What is the difference, in inches, between the tallest plant and the shortest plant? Use the space below to show your work.

Answer

© Third Space Learning 2024. You may photocopy this page.

Unit 2
11 questions

You are NOT allowed to use a calculator.

1 **Part A:**
Enter your answer in the space provided.

7.2 x 0.1 = _____

Part B:
Enter your answer in the space provided.

7.2 ÷ 0.1 = _____

2

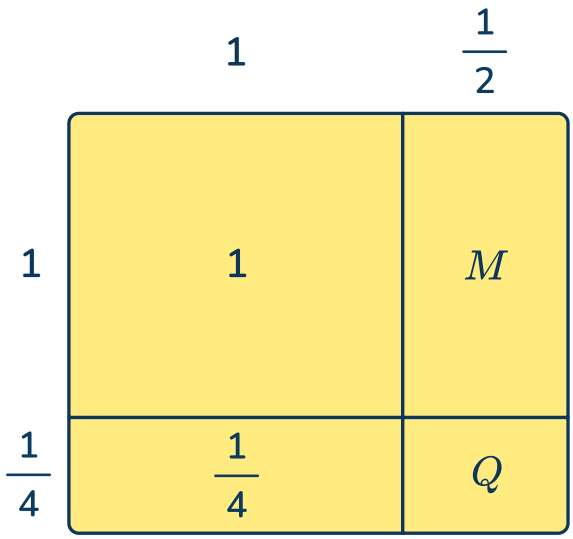

Diego is solving $1\frac{1}{2} \times 1\frac{1}{4}$. He draws the model below.

© **Third Space Learning 2024.** You may photocopy this page.

Part A:

Determine the number that each letter in the model represents and explain each of your answers.

Answer

Part B:

Write an expression representing the area.

Answer

Part C:

Find the product.

Answer

© **Third Space Learning 2024.** You may photocopy this page.

3 Harley has been measuring a plant for a science project. The flower has grown $\frac{1}{3}$ of an inch each week and has grown a total of 2 inches taller. How many weeks has Harley been measuring this flower? Use the space to write your answer.

Answer:_____

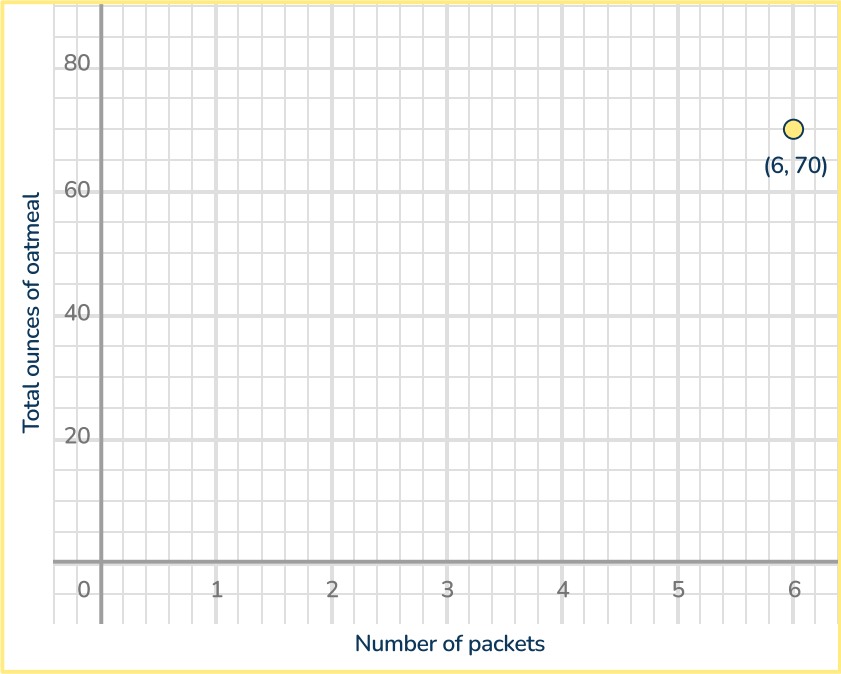

4 The graph shows the total number of ounces in any number of packets of oatmeal.

Select the statement that correctly explains the meaning of (6, 70) on the graph.

A. Each packet of oatmeal is 20 ounces.
B. 6 packets of oatmeal weigh 70 ounces.
C. 70 packets of oatmeal have 6 total ounces.
D. There are 72 ounces in 6 packets of oatmeal.

© Third Space Learning 2024. You may photocopy this page.

5 Jayson volunteers at a zoo. He helps feed the animals based on the following rules.

- A lion eats $\frac{2}{3}$ the amount of food as a tiger.
- A cheetah eats $\frac{3}{2}$ the amount of food as a tiger.

Based on the information above, which statement is true?

A. A cheetah and a lion eat the same amount of food.
B. A lion eats more than a tiger.
C. A cheetah eats less than a lion.
D. A lion eats less than a cheetah.

6 Use the space provided to complete each conversion.

6 mm = _____ cm

6 cm = _____ m

_____ m = 6 km

© Third Space Learning 2024. You may photocopy this page.

7

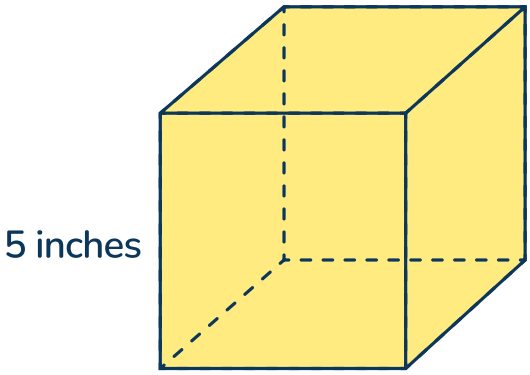

Part A:

Write an expression representing the volume of the cube. Use the space to write your answer.

Answer

Part B:

Find the volume of the cube. Use the space to show your work.

Answer

© Third Space Learning 2024. You may photocopy this page.

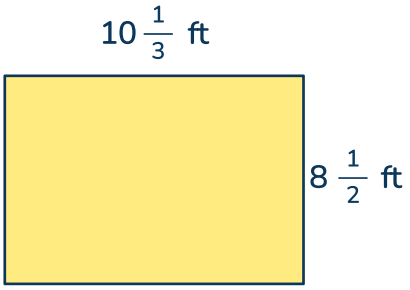

8 Muhammad is getting new carpet installed in his bedroom. The diagram below shows the dimensions of his bedroom floor. If the carpet covers the entire floor, find the area of the carpet. Use the space below to show your work.

Answer

© Third Space Learning 2024. You may photocopy this page.

9 Maddie and her team like to drink gatorade to stay hydrated. The team cooler can hold 6 gallons of gatorade.

Part A:
Maddie fills 5 bottles with gatorade with each bottle holding 16 ounces each. How many ounces of gatorade will be left in the cooler? Use the space to show your work and write your answer.

Answer

Part B:
The coach fills 6 more bottles with gatorade and a pitcher that holds a $\frac{1}{2}$ gallon. How many ounces of gatorade will now be left in the team cooler? Use the space to show your work and write your answer.

Answer

10 Solve and enter your answer in the box.

$$\frac{2}{3} + \frac{4}{5} - \frac{3}{10}$$

Answer

© **Third Space Learning 2024.** You may photocopy this page.

11 A farmer planted a seed and then measured the height of the plant each week for ten weeks, rounded to the nearest inch. The table shows the data the farmer collected.

Week	1	2	3	4	5	6	7	8	9	10
Height	1 in.	2 in.	4 in.	5 in.	7 in.	11 in.	13 in.	14 in.	15 in.	16 in.

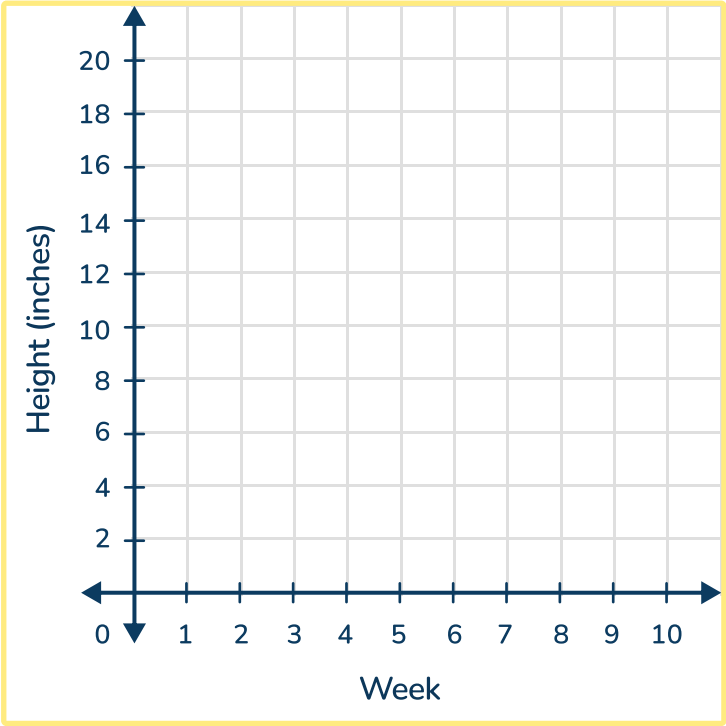

Part A:

Plot each pair of numbers on the coordinate grid below.

Part B:

Between which two weeks did the plant make the greatest amount of growth? Use your graph to explain.

Answer

© Third Space Learning 2024. You may photocopy this page.

Answer Key

Unit 1 No Calculator			
Item number	Correct answer	Standard(s)	DOK
1	D	**5.OA.B.3**	DOK 2
2	28	**5.MD.C.4**	DOK 3
3	Part A: $b = 15 \times 9$ $b = 135$ Part B: $2 times the amount of feet cost = 2 x 48 Part C: $96 for the border	**5.OA.A.2** **5.NF.B.4b**	DOK 3
4	C	**5.NBT.A.1**	DOK 2
5	B,C,D	**5.NF.B.3**	DOK 2
6	240	**5.OA.1**	DOK 1
7	0	**5.NBT.B.5**	DOK 2
8	Michelle's statement is not correct because rectangles are a special type of parallelogram meaning that they are ALWAYS parallelograms.	**5.G.B.4**	DOK 3

© **Third Space Learning 2024.** You may photocopy this page.

Unit 1 No Calculator			
Item number	Correct answer	Standard(s)	DOK
9	Part A: 2 x 9.87 = 19.74 (watermelon) 3 x 0.72 = 2.16 (bunches of bananas) 19.74 + 2.16 = 21.90 $21.90 Part B: $9.87 (watermelon) $1.29 (avocado) 9.87 + 1.29 = 11.16 The cost is $11.16 – so no you will not have enough money because you only have $11	**5.NBT.B.7**	DOK 3
10	$2\frac{5}{6}$	**5.NF.B.4b**	DOK 2
11	D	**5.OA.A.2**	DOK 2
12	C	**5.NBT.A.3**	DOK 1

© **Third Space Learning 2024.** You may photocopy this page.

Unit 2 No Calculator			
Item number	Correct answer	Standard(s)	DOK
1	C	**5.NBT.B.7**	DOK 2
2	Answers vary: 86.31°, 86.26°, 86.32°	**5.NBT.A.4**	DOK 2
3	Part A: 28 + 102 = 130 cubic ft Part B: 130 - 68 =62 cubic ft	**5.MD.C.5a**	DOK 2
4	(5, 6)	**5.G.A.2**	DOK 1
5	12,380.81	**5.NBT.A.4**	DOK 1
6	A, D, E	**5.G.B.3**	DOK 2
7	$\frac{4}{5}$	**5.NF.B.3**	DOK 2
8	Part A: $1\frac{1}{8}+1\frac{1}{8}+1\frac{5}{8}=3\frac{7}{8}$ Part B: $2-1\frac{1}{8}=\frac{7}{8}$	**5.MD.B.2**	DOK 2

© **Third Space Learning 2024.** You may photocopy this page.

Unit 3 No calculator			
Item number	Correct answer	Standard(s)	DOK
1	Part A: 0.72 Part B: 72	**5.NBT.A.2**	DOK 1
2	Part A: M = $\frac{1}{2}$ Q = $\frac{1}{8}$ Part B: Area = 1 + $\frac{1}{2}$ + $\frac{1}{4}$ + $\frac{1}{8}$ Part C: $1\frac{7}{8}$	**5.NF.B.4b**	DOK 3
3	2 ÷ $\frac{1}{3}$ = 2 x 3 = 6 6 weeks	**5.NF.B.3**	DOK 2
4	B	**5.G.A.2**	DOK 1
5	D	**5.NF.B.5a**	DOK 2
6	6 mm = 0.6cm 6 cm = 0.06 m 6000 m = 6 km	**5.MD.A.1**	DOK 1
7	Part A: $V = 5 \times 5 \times 5$ Part B: Volume = 125 cubic inches	**5.MD.C.5b**	DOK 2

© **Third Space Learning 2024.** You may photocopy this page.

Unit 3 No calculator			
Item number	Correct answer	Standard(s)	DOK
8	$10\frac{1}{3} \times 8\frac{1}{2} = 87\frac{5}{6}$ $87\frac{5}{6}$ square feet	**5.NF.B.4b**	DOK 1
9	Part A: 1 gallon = 128 fluid oz 8 gallons = 768 fluid oz 5 x 16 = 80 oz 768 - 80 = 688 fluid oz left Part B: 6 x 16 = 96 fluid oz $\frac{1}{2}$ gallon = 64 fluid oz 96 + 64 = 160 fluid oz 688 - 160 = 528 fluid oz left	**5.OA.A.1** **5.MD.A.1**	DOK 3
10	$\frac{2}{3} + \frac{4}{5} - \frac{3}{10} =$ $\frac{20}{30} + \frac{24}{30} - \frac{9}{30} = \frac{35}{30} = \frac{7}{6}$ $\frac{7}{6} = 1\frac{1}{6}$	**5.NF.A.1**	DOK 1

© **Third Space Learning 2024.** You may photocopy this page.

Unit 3 No calculator			
Item number	Correct answer	Standard(s)	DOK
11	Students must recognize that they can create ordered pairs from the data in the table. The ordered pairs are as follows: (1,1) (2,3) (3,4) (4,5) (5,7) (6,10) (7,12) (8,13) (9,15) (10,16) Each ordered pair plotted on the coordinate grid. 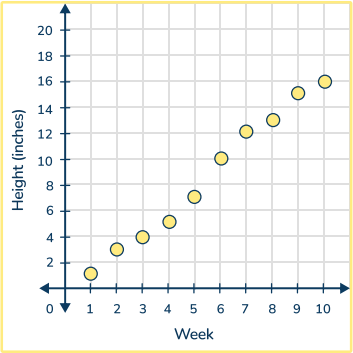 **Part B:** The plant made the greatest amount of growth between week 5 and 6. This is shown on the grid as the points make the greatest vertical jump between those two weeks (7 inches to 10 inches)	**5.G.A.1** **5.G.A.2**	DOK 3

Breakdown of Assessment by domain				
Operations and Algebraic thinking (OA)	Number and Operations in Base Ten (NBT)	Number and Operations - Fractions (NF)	Measurement and Data (MD)	Geometry (G)
15%	23%	26%	18%	18%

© **Third Space Learning 2024.** You may photocopy this page.

Do you have a group of students who need a boost in math?

Each student could receive a personalized lesson every week from our specialist one-on-one math tutors.

- Differentiated instruction for each student
- Aligned to your state's standard
- Scaffolded learning to close gaps

Speak to us

thirdspacelearning.com/us/

(929) 298 - 4593

hello@thirdspacelearning.com

THIRD SPACE LEARNING