THIRD SPACE LEARNING

GCSE Exam Questions

Rotation | Geometry & Measure

GCSE Exam Questions: Rotation

1)

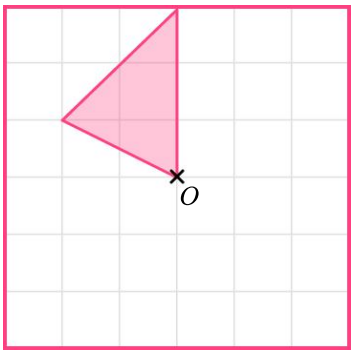

On the grid, rotate the triangle 180° clockwise about the point O.

(2 marks)

2)

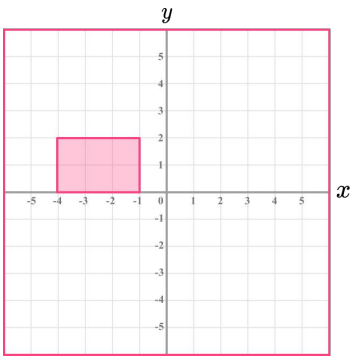

Rotate the rectangle 90° anticlockwise about (0,0)

(2 marks)

3)

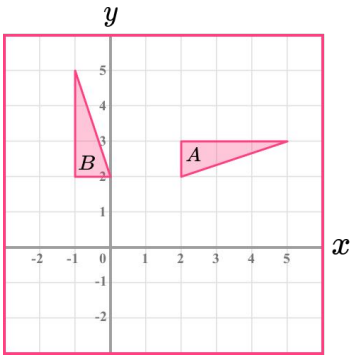

Describe fully the single transformation which maps shape **A** onto shape **B**.

(3 marks)

GCSE Exam Questions: Rotation Answers

	Question	Answer	Marks
1)	On the grid, rotate the triangle 180° clockwise about the point O. 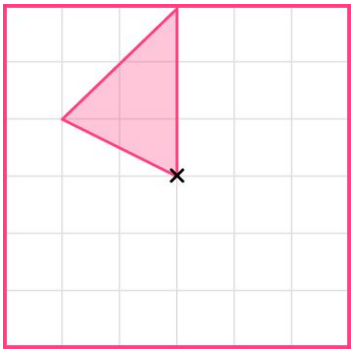	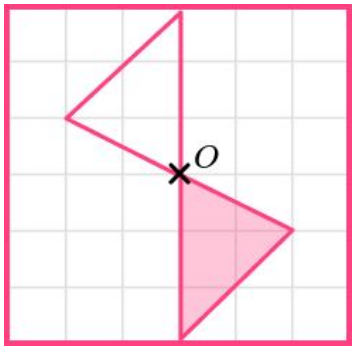 Rotation 180° Rotation in the correct position	**(1)** **(1)**
2)	Rotate the rectangle 90° anticlockwise about (0,0). 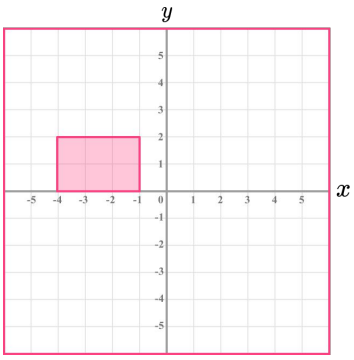 	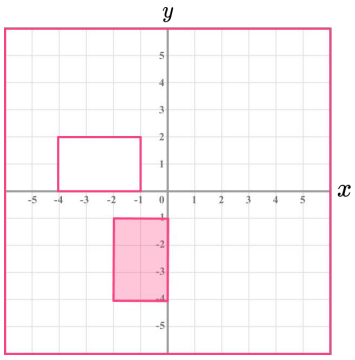 Rotation 90° Rotation in the correct position	**(1)** **(1)**
3)	Describe fully the single transformation which maps shape **A** onto shape **B**. 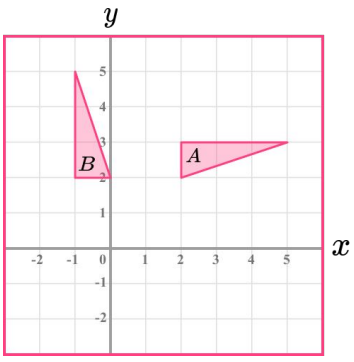 	Rotation 90° anticlockwise About the point (1,1)	**(1)** **(1)** **(1)**

Where to go next?

For more diagnostic questions, and GCSE maths revision resources and worksheets to support students in fixing any misconceptions take a look at the free Third Space Learning GCSE maths revision pages.

Scan the QR code to discover our library of FREE GCSE maths revision resources

Do you have KS4 students who need additional support in maths?

Our specialist tutors will help students to develop the skills they need to succeed at GCSE in weekly one to one online revision lessons. Trusted by secondary schools across the UK.

Visit thirdspacelearning.com to find out more.

THIRD SPACE LEARNING